HİSAR OKULLARI
2009 – 2010 EĞİTİM ÖĞRENİM YILI
3. SINIF ÖDEVİ

Adı Soyadı:

19/ 03/ 2010
Cuma

TÜRKÇE

Aşağıdaki bulmacayı ok işareti yönünde (→) doldurarak çözünüz.

Çocuk diğerlerine neyi gösteriyor?	"aciz" sözcüğünün eş anlamlısı	Çizmeyi tutan çocuğun beline bağladığı şey →							"yolculuk" sözcüğünün eş anlamlısı
↓	↓	"g" harfi alfabemizin kaçıncı harfidir. →						"saz" sözcüğünün ilk harfi →	↓
		"kâr" sözcüğünün zıt anlamlısı →						Alfabemizdeki altıncı harf →	
		"açlık" sözcüğünün zıt anlamlısı	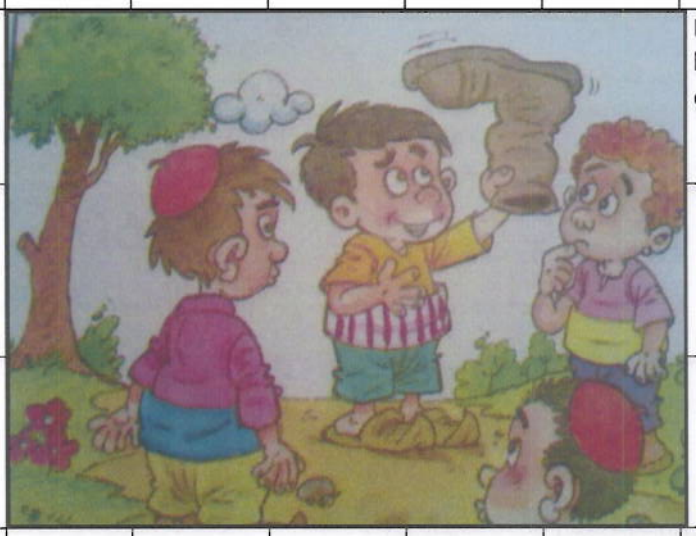					Resimde kaç bereli çocuk var?	
		↓						↓	
	Sıvı ölçü birimi	→							
"bir" sözcüğünün ortadaki harfi	Akşam erken u.....m	→							
↓	"temiz" sözcüğünün zıt anlamlısı	→					Katı ölçü birimi	→	

3. SINIF MATEMATİK ÖDEVİ

Aşağıdaki tabloda verilen yüzeyleri kullanarak hangi geometrik cisimleri elde ederiz?

YÜZEYLER	GEOMETRİK CİSİM
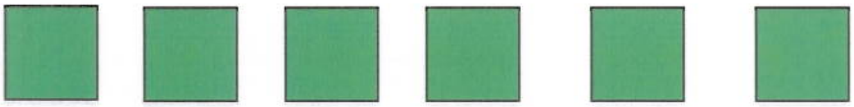	.....
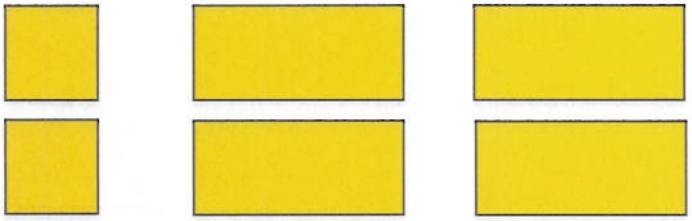	....
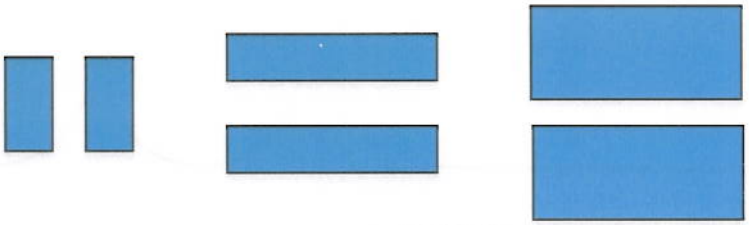	....
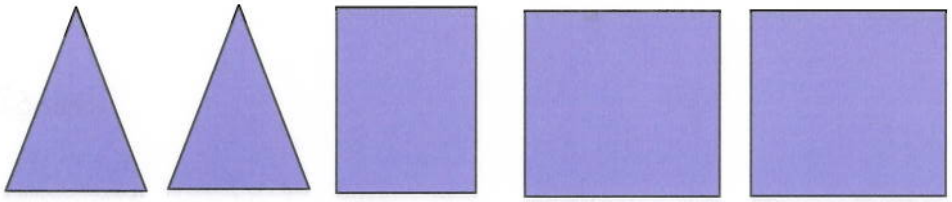	....
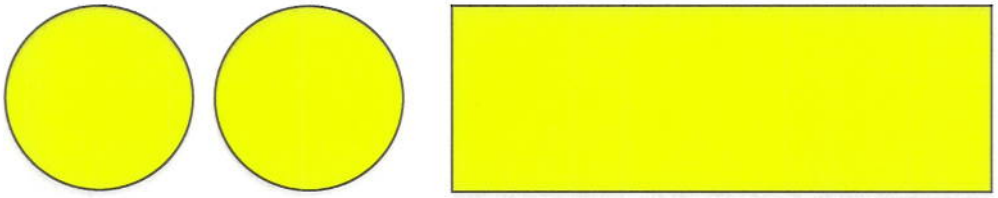	.....

Öğrenci Veli Öğretmen